Easy Addition Worksheet

for First Graders

atozprintable.com

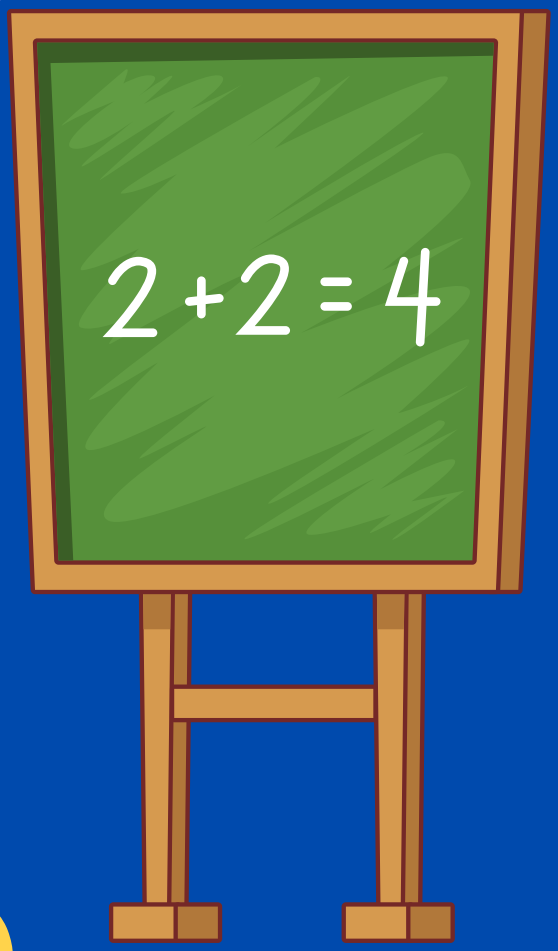

atozprintable.com

Name _____ Date _____

ADDITION TO 5

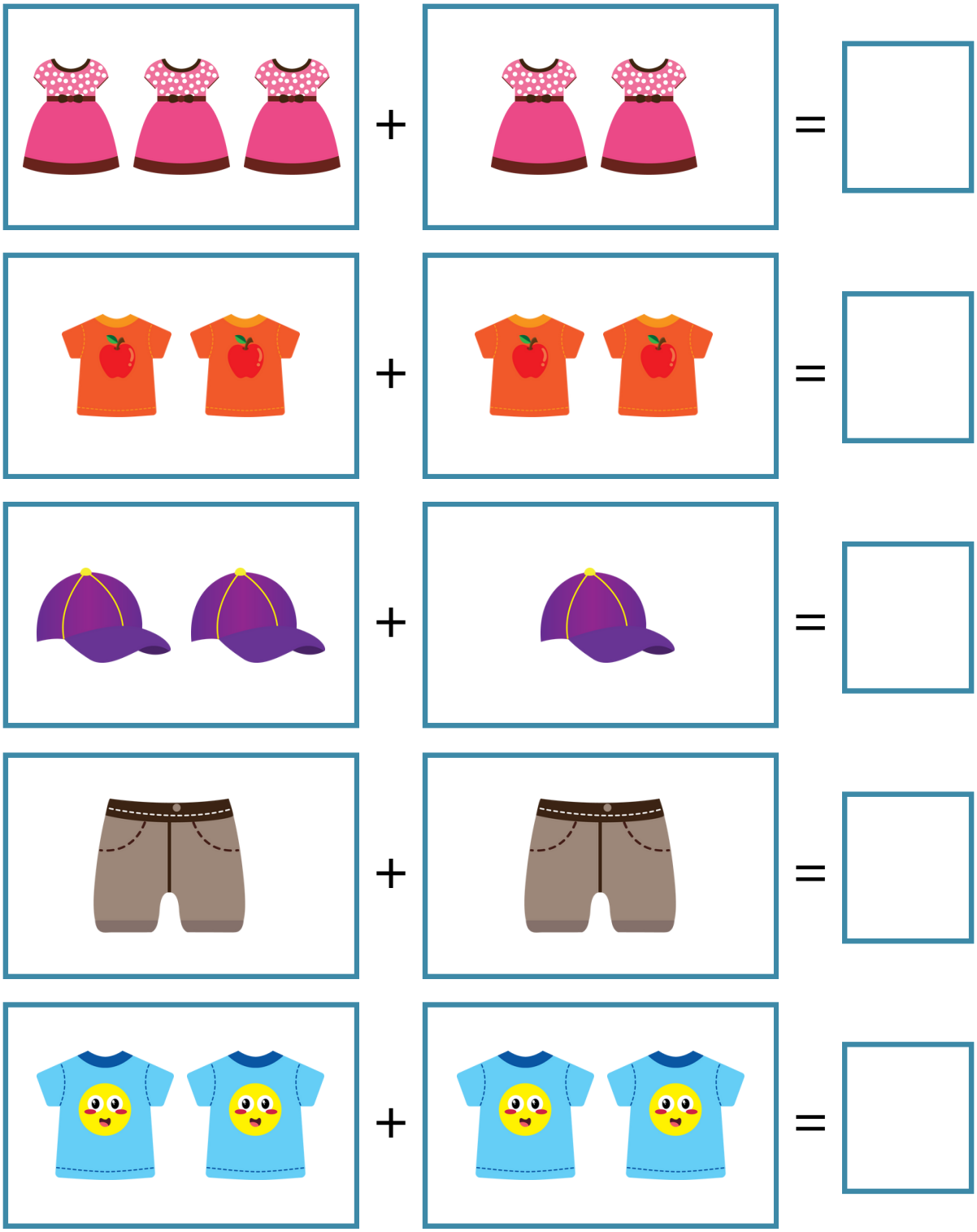

Count the pictures. Add and write the correct sum in the box.

atozprintable.com

Name _____ Date _____

ADDITION TO 5

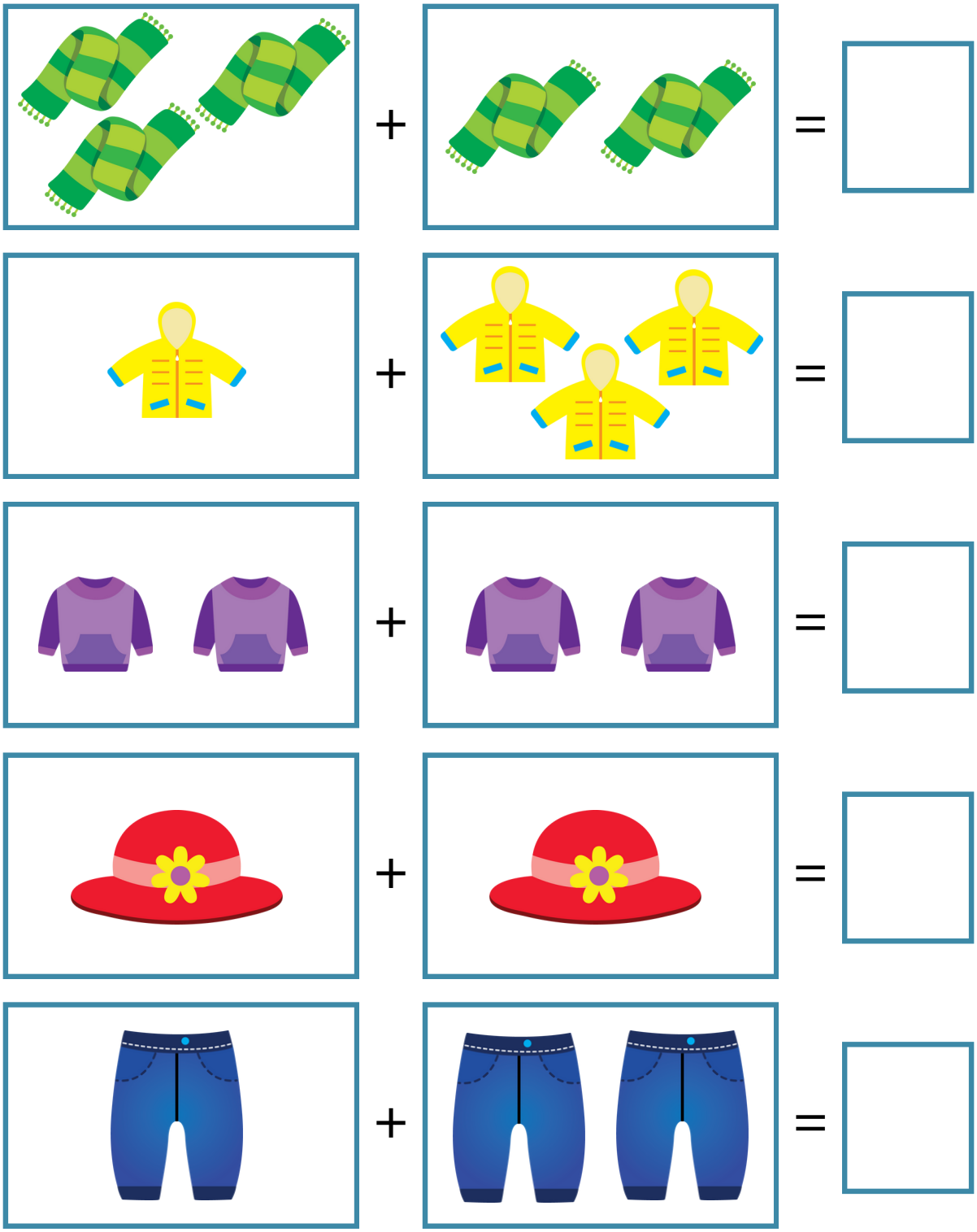

Count the pictures. Add and write the correct sum in the box.

atozprintable.com

Name _____ Date _____

ADDITION TO 5

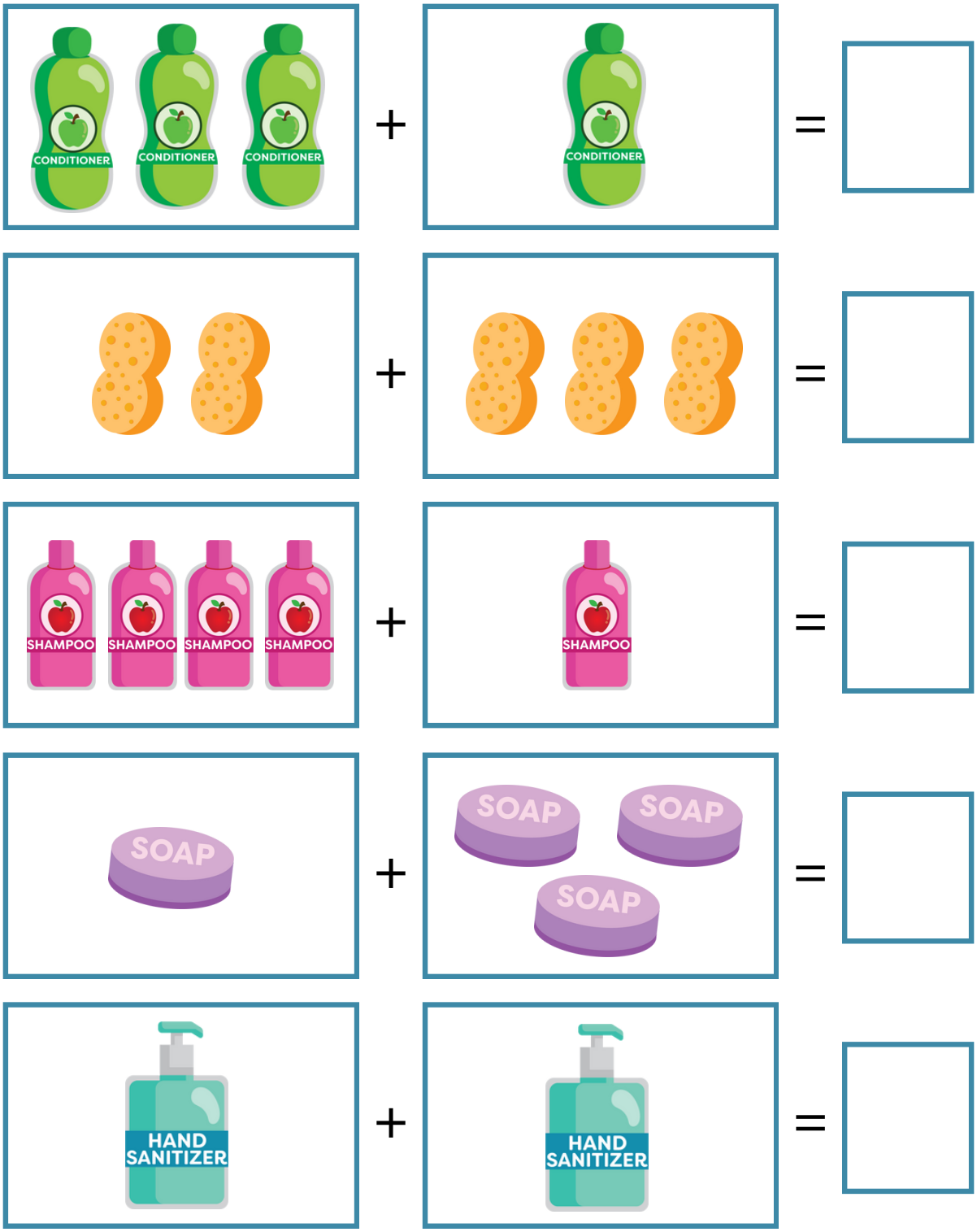

Count the pictures. Add and write the correct sum in the box.

atozprintable.com

Name _____ Date _____

ADDITION TO 5

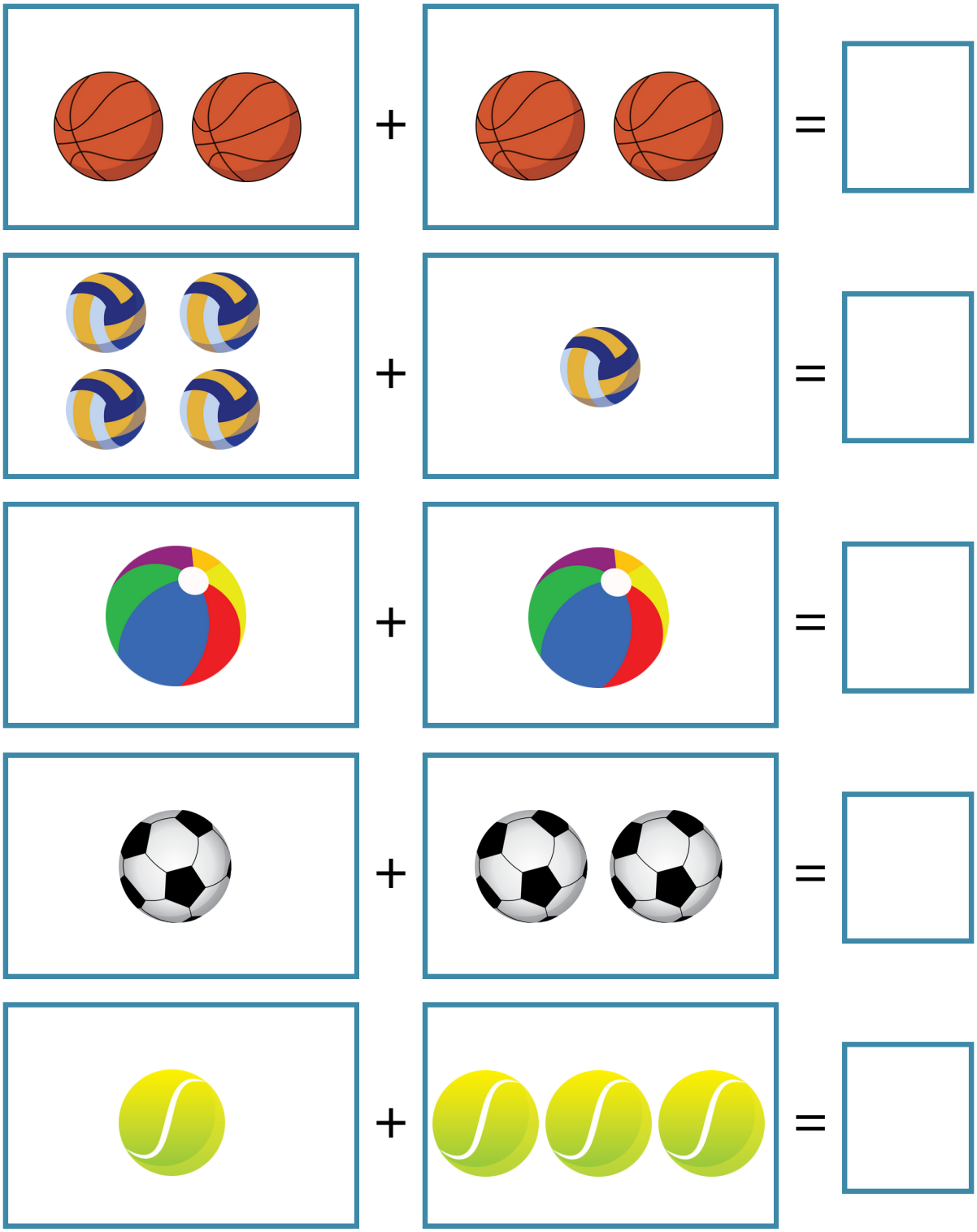

Count the pictures. Add and write the correct sum in the box.

atozprintable.com

Name _____ Date _____

ADDITION TO 5

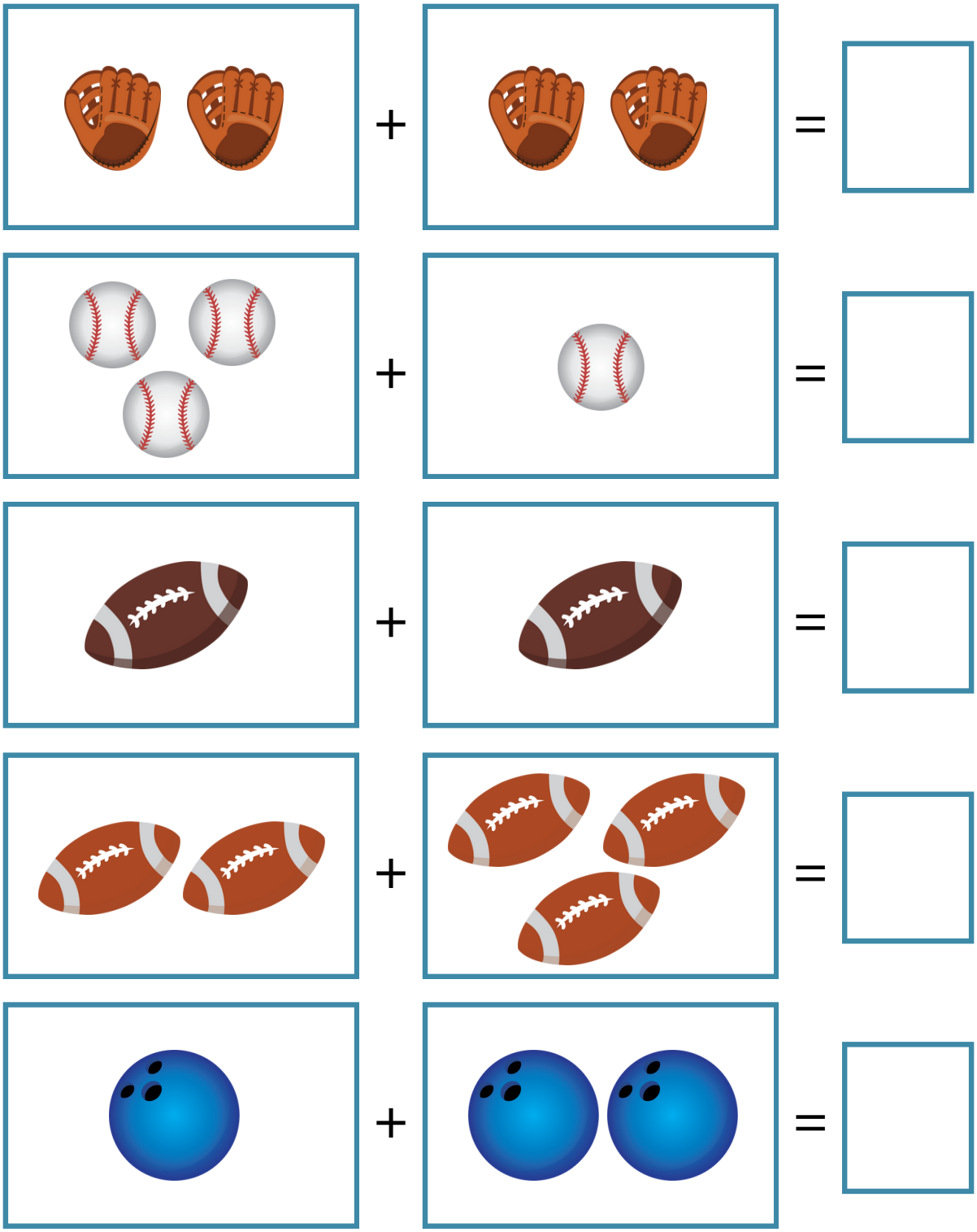

Count the pictures. Add and write the correct sum in the box.

atozprintable.com

Name _____ Date _____

ADDITION TO 10

Count the pictures. Add and write the correct sum in the box.

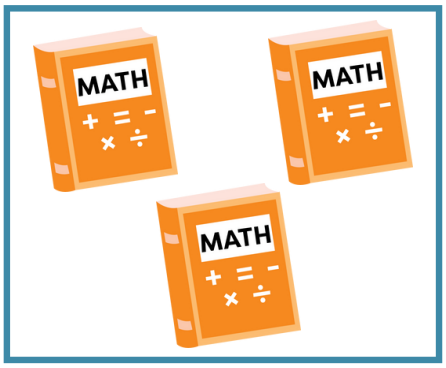

+

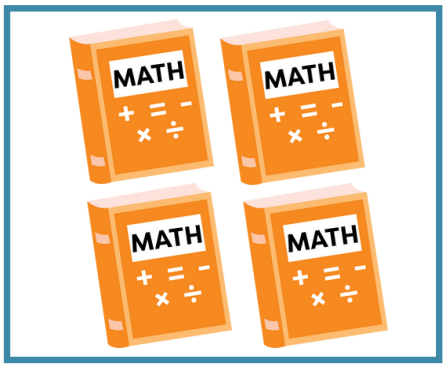

= ☐

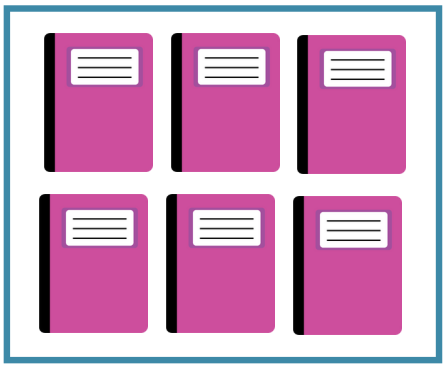

+

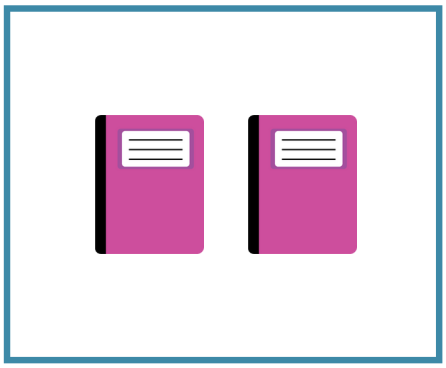

= ☐

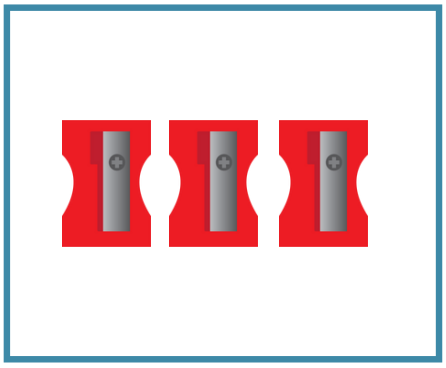

+

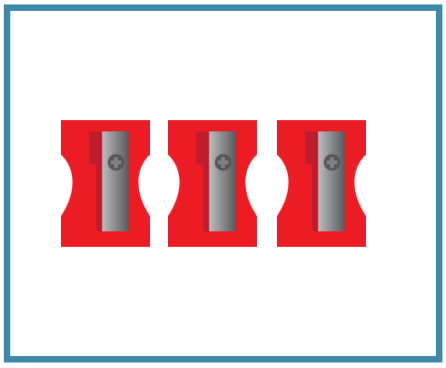

= ☐

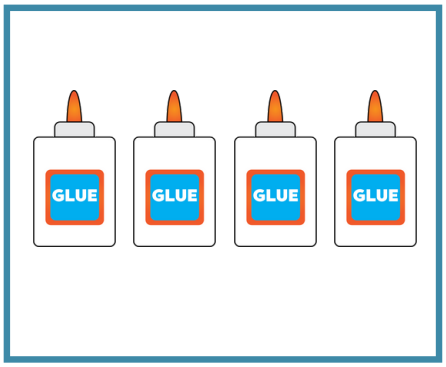

+

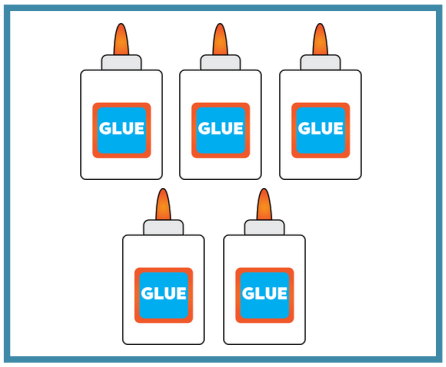

= ☐

atozprintable.com

Name _____ Date _____

ADDITION TO 10

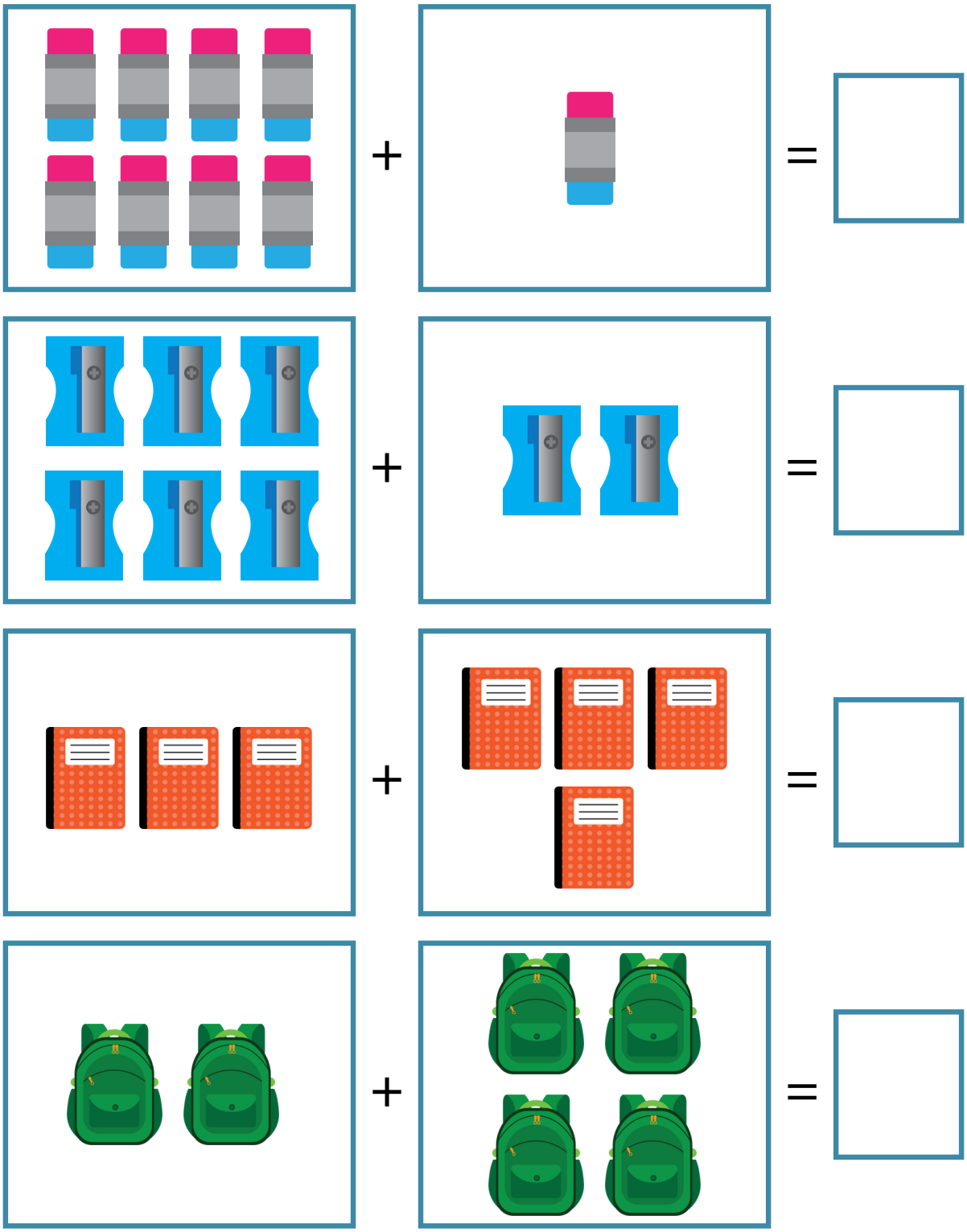

Count the pictures. Add and write the correct sum in the box.

atozprintable.com

Name _____ Date _____

ADDITION TO 10

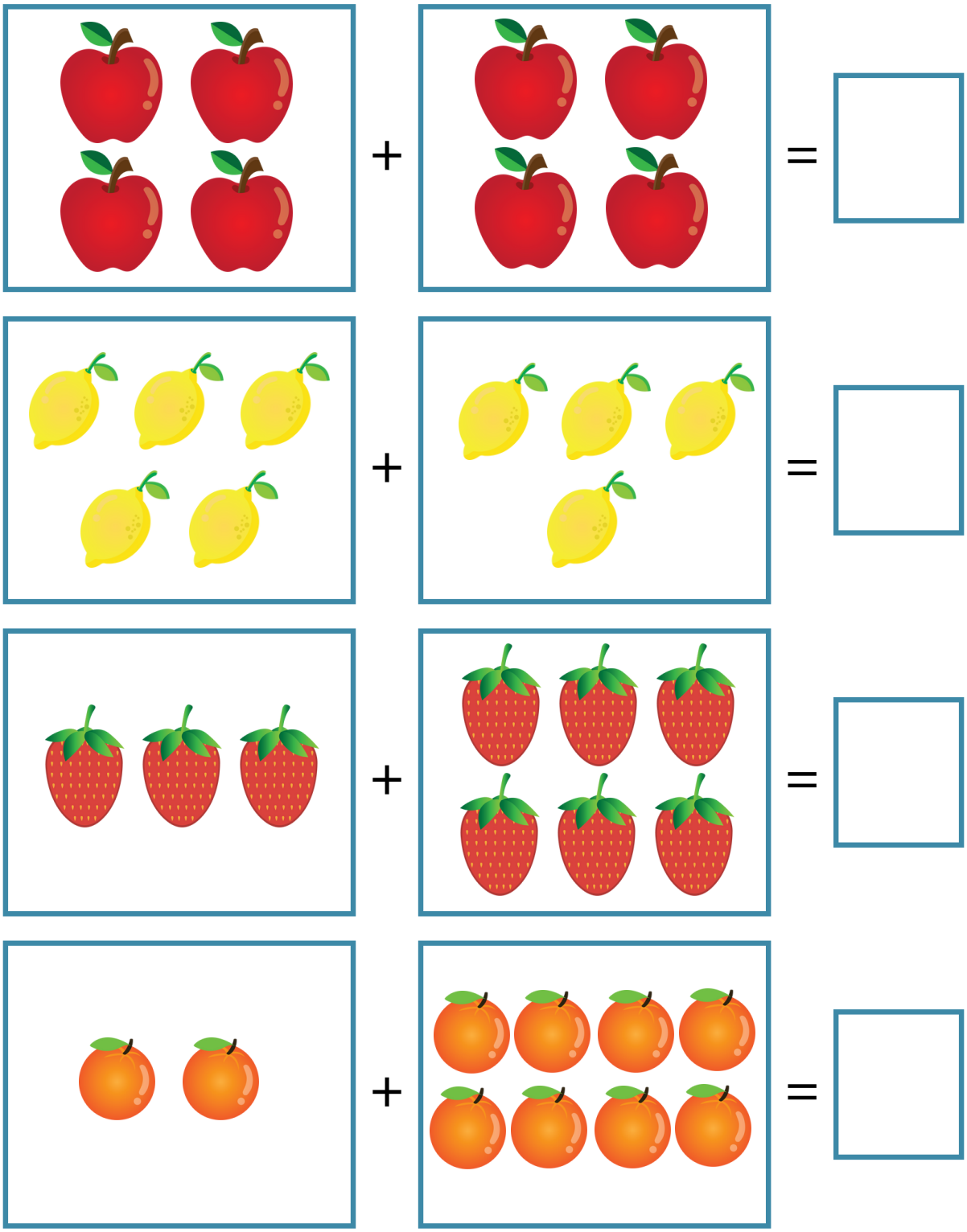

Count the pictures. Add and write the correct sum in the box.

atozprintable.com

Name _____ Date _____

ADDITION TO 10

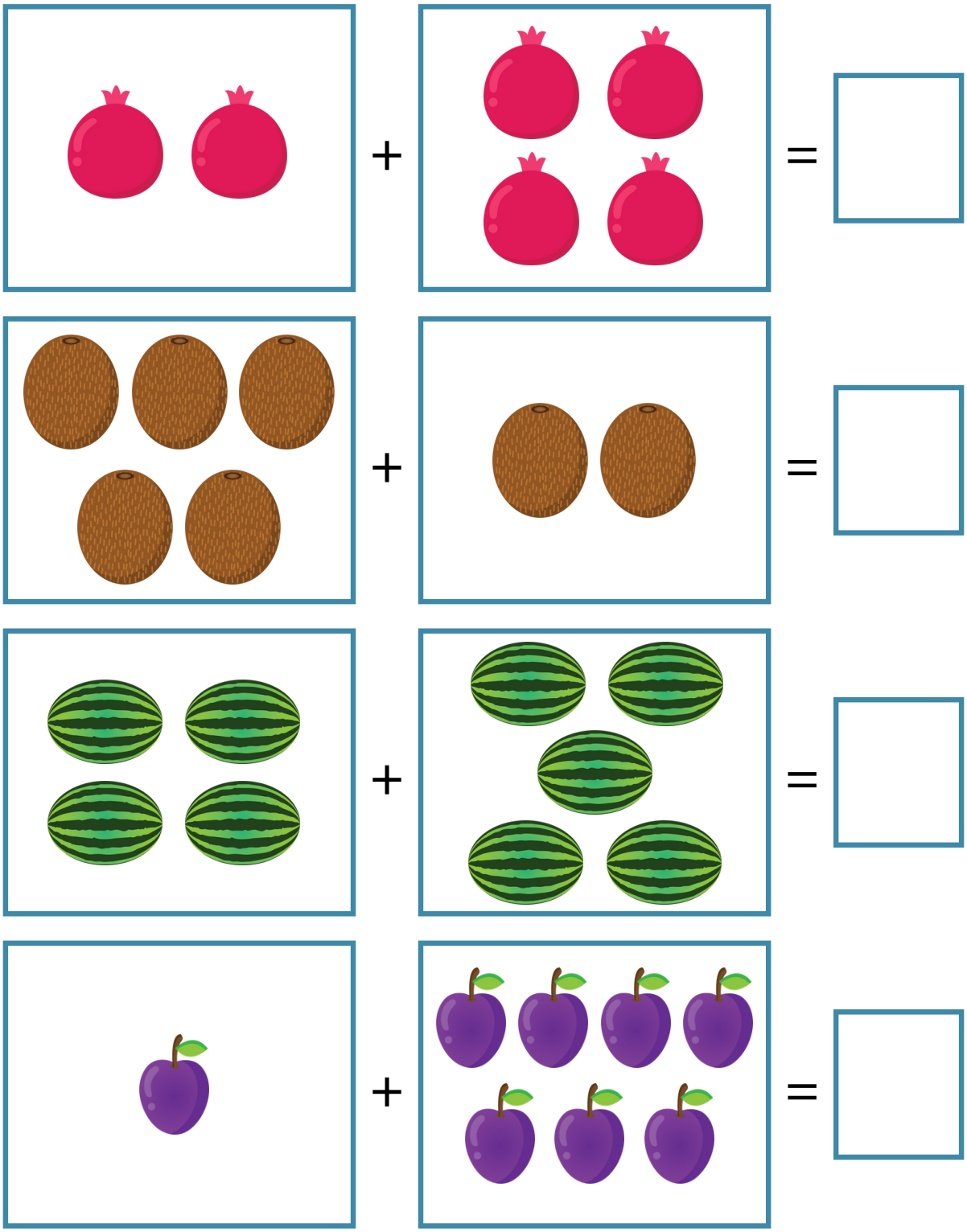

Count the pictures. Add and write the correct sum in the box.

atozprintable.com

Name _____ Date _____

ADDITION TO 10

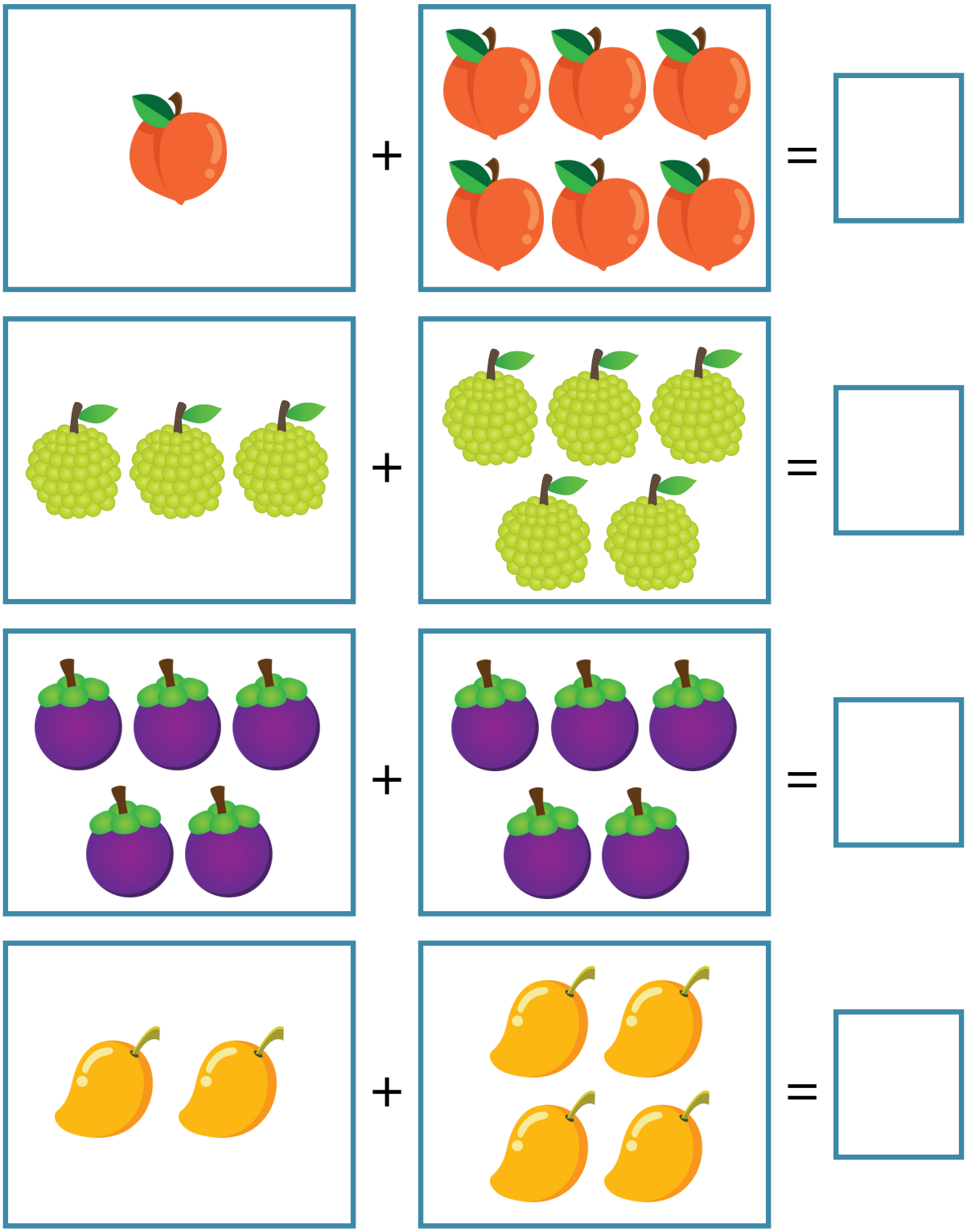

Count the pictures. Add and write the correct sum in the box.

atozprintable.com

Name _____ Date _____

ADDITION TO 15

Count the pictures. Add and write the correct sum in the box.

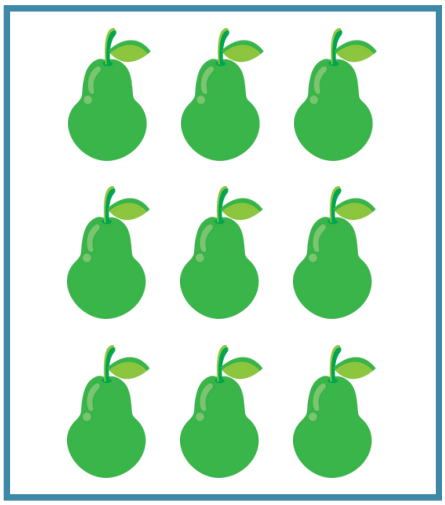

+

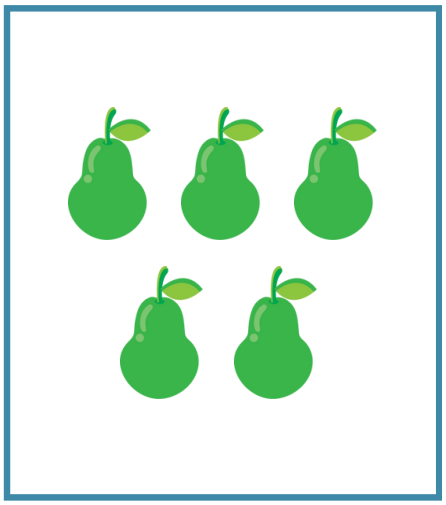

= ☐

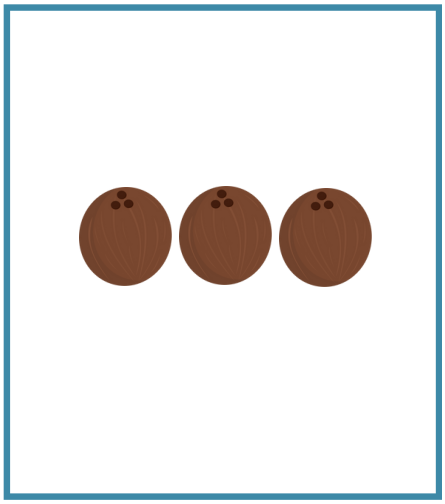

+

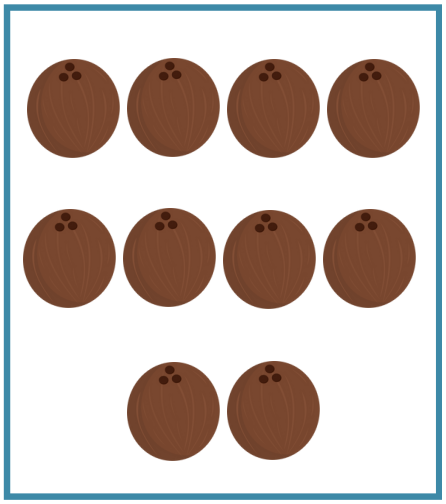

= ☐

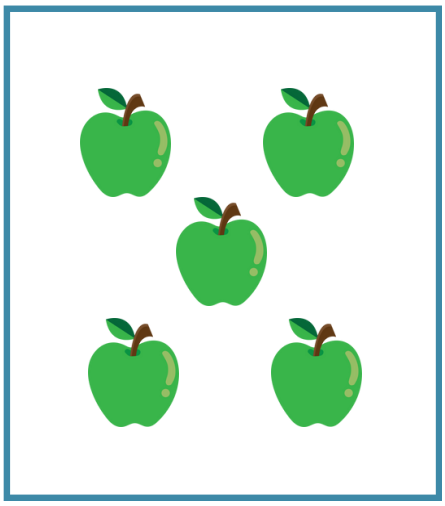

+

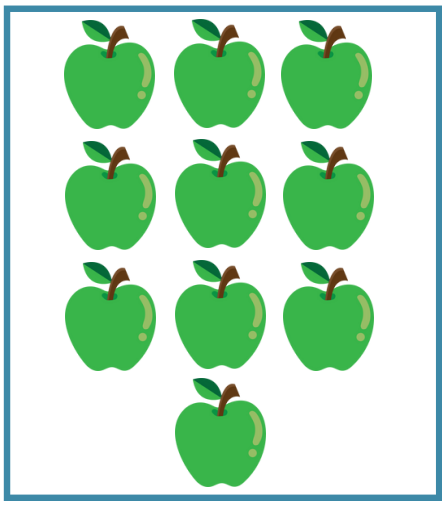

= ☐

atozprintable.com

Name _____ Date _____

ADDITION TO 15

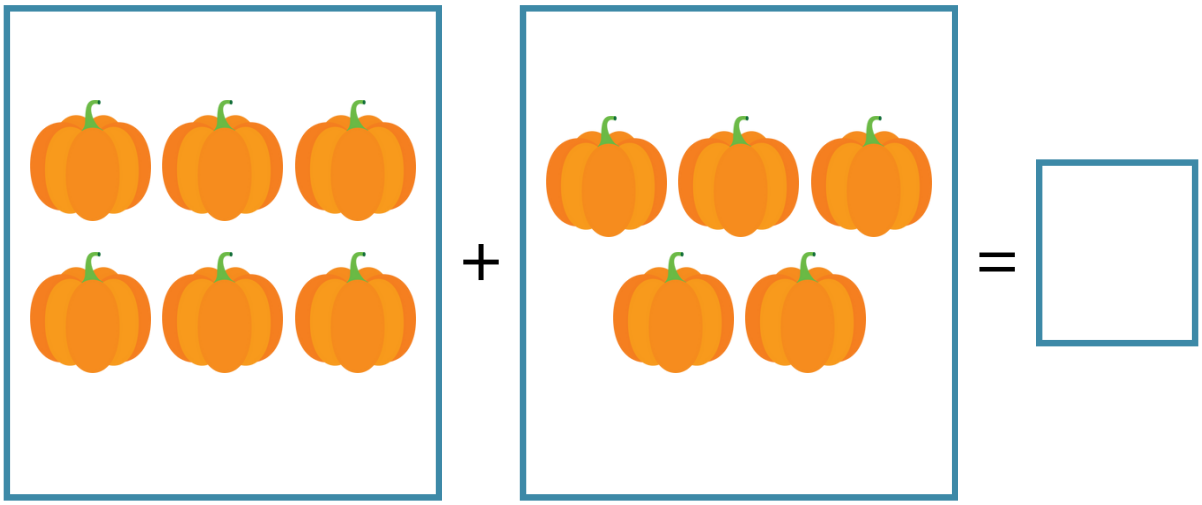

Count the pictures. Add and write the correct sum in the box.

+

= ☐

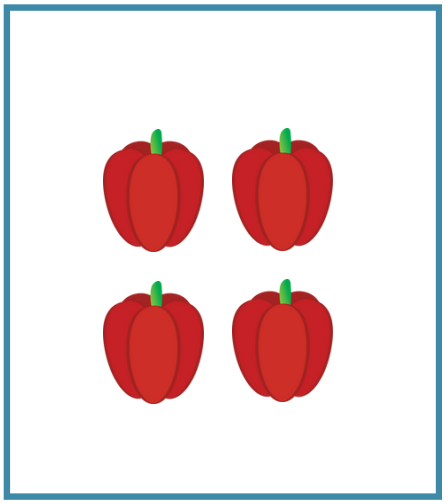

+

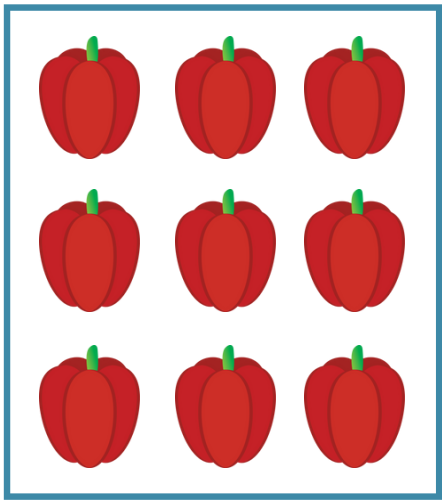

= ☐

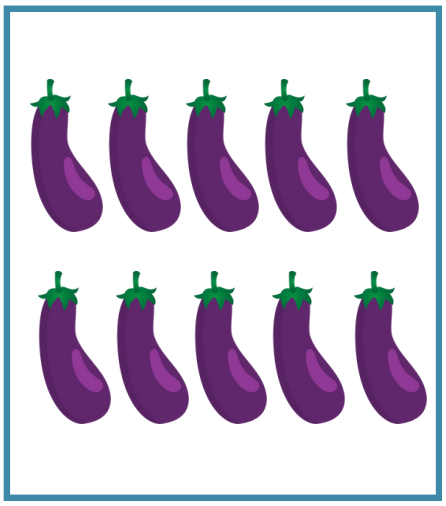

+

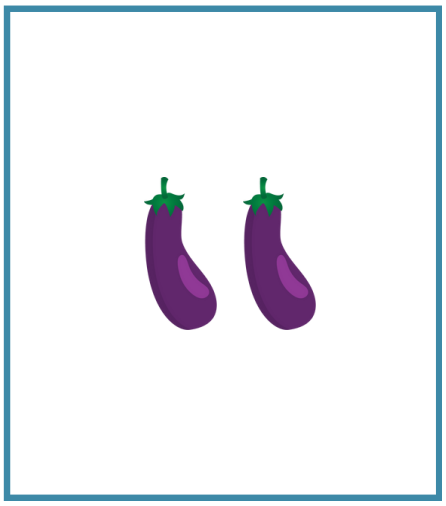

= ☐

atozprintable.com

Name _____ Date _____

ADDITION TO 15

Count the pictures. Add and write the correct sum in the box.

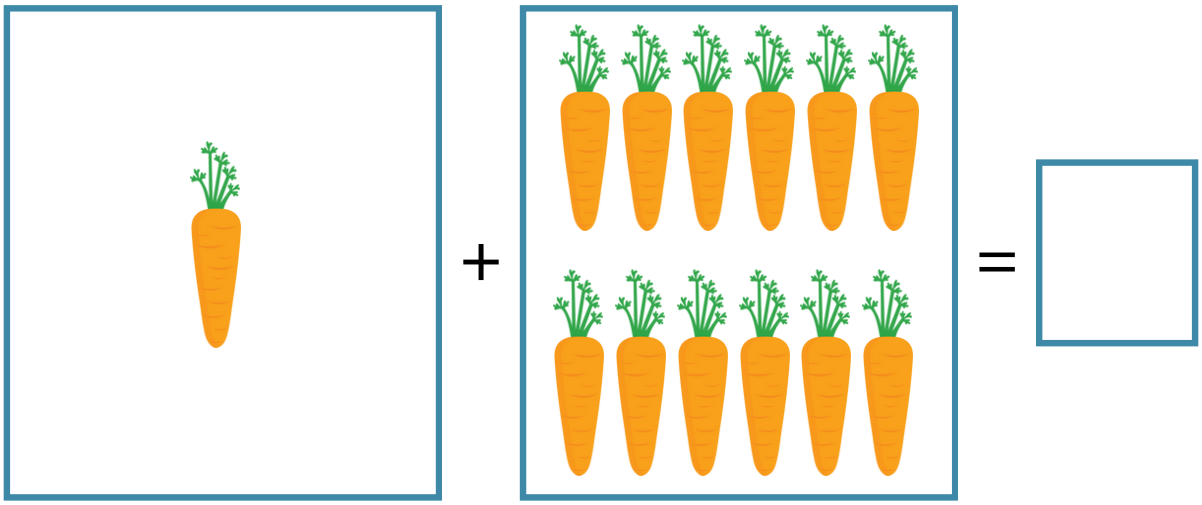

+ = ☐

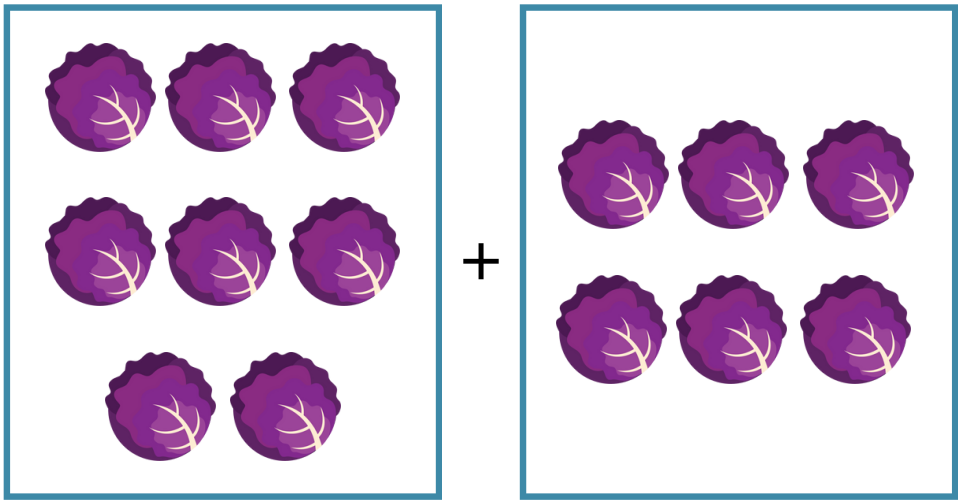

+ = ☐

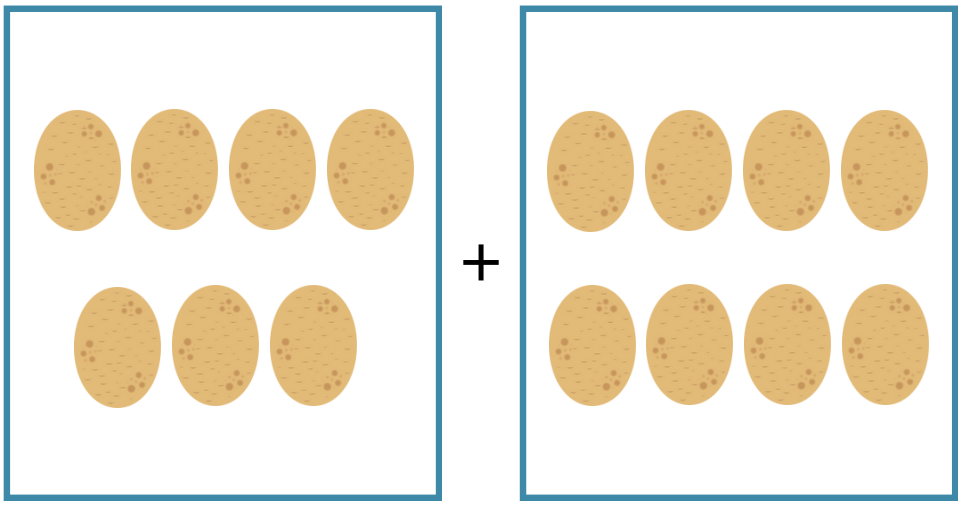

+ = ☐

atozprintable.com

Name _____ Date _____

ADDITION TO 15

Count the pictures. Add and write the correct sum in the box.

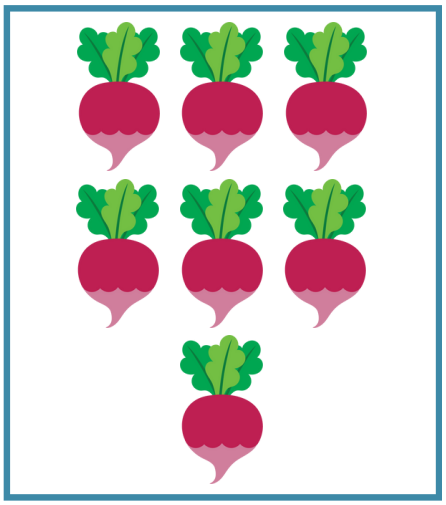

+

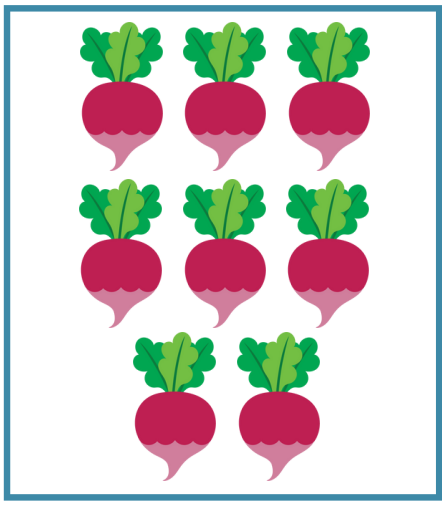

= ☐

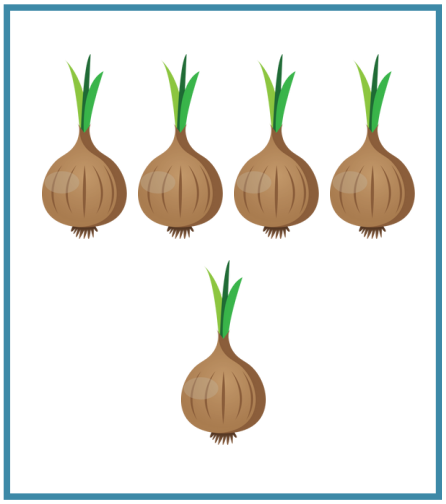

+

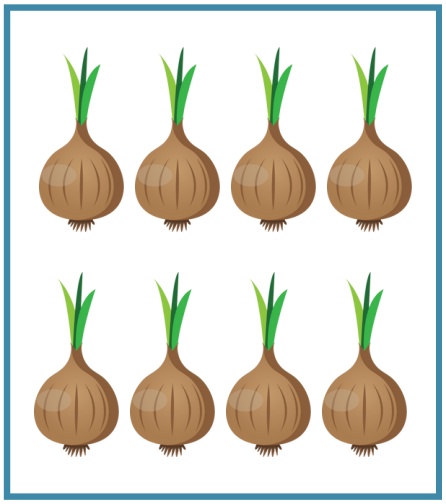

= ☐

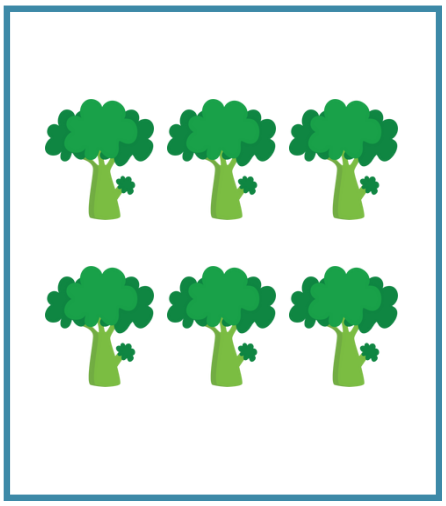

+

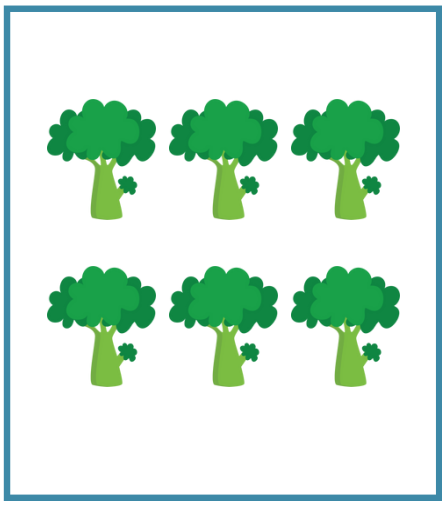

= ☐

atozprintable.com

Name _____ Date _____

ADDITION TO 15

Count the pictures. Add and write the correct sum in the box.

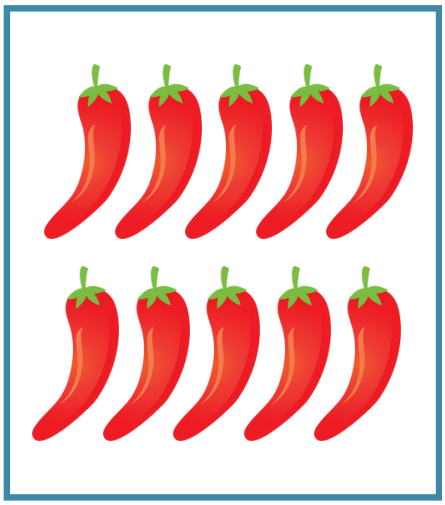

+

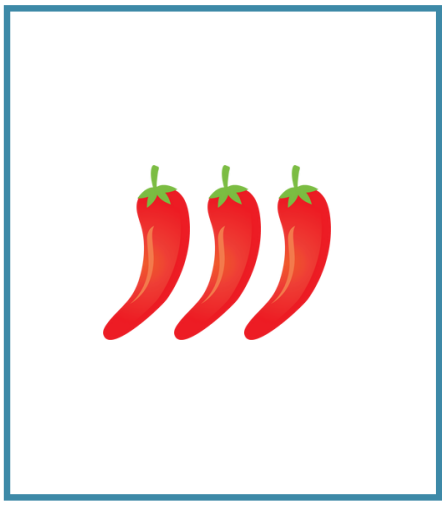

= ☐

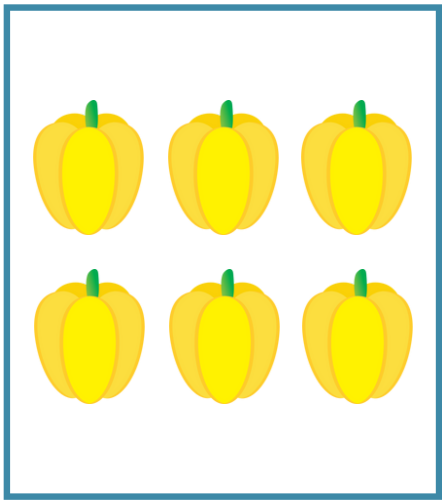

+

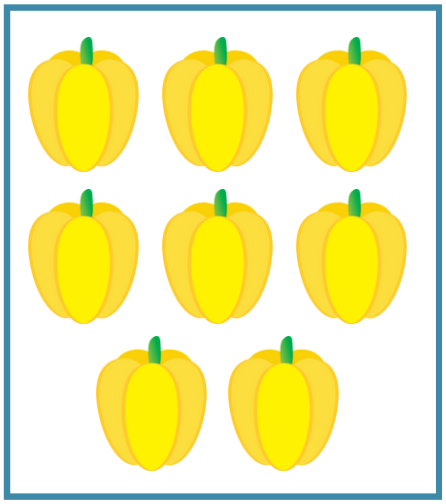

= ☐

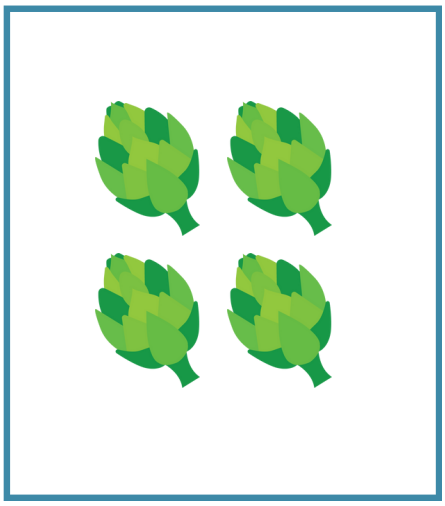

+

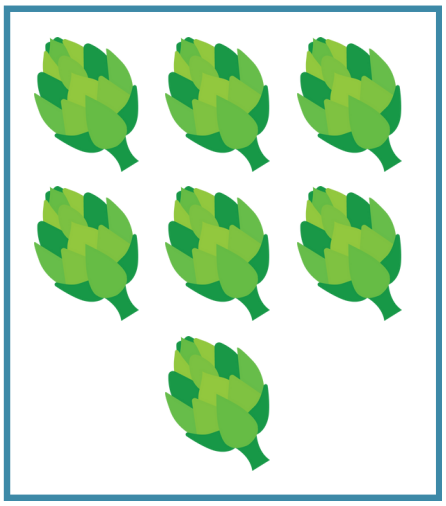

= ☐

atozprintable.com

Name _____ Date _____

ADDITION TO 20

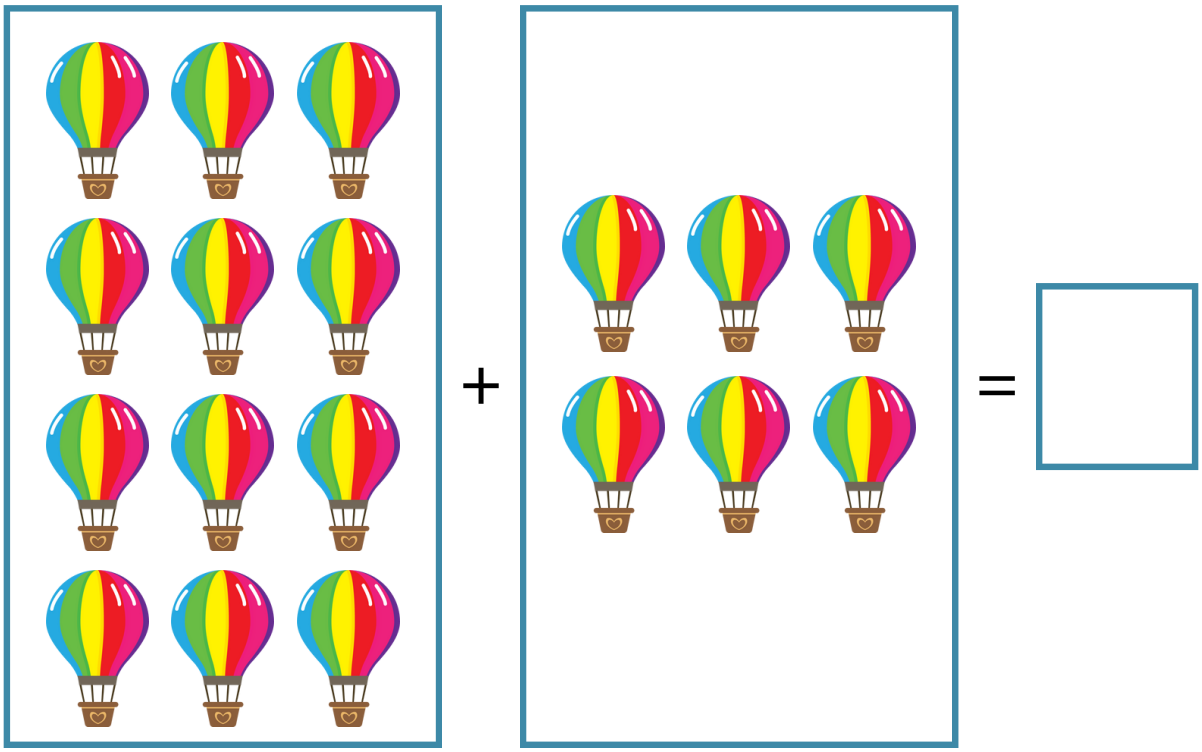

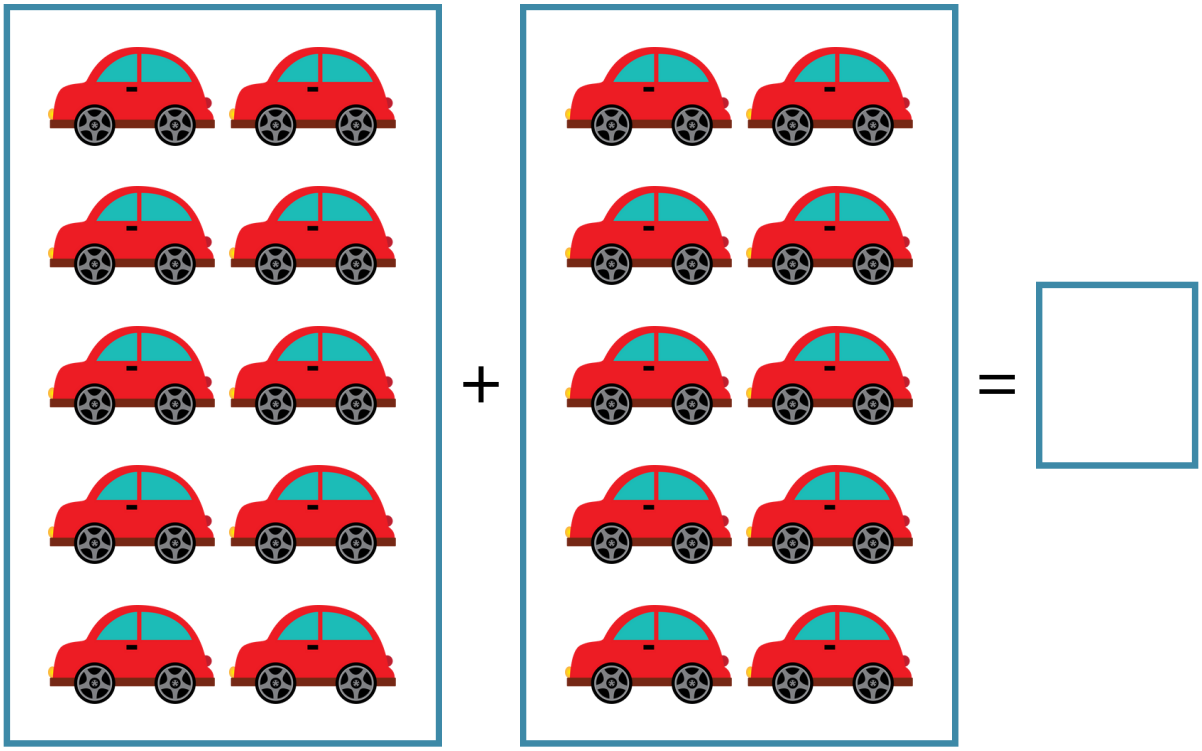

Count the pictures. Add and write the correct sum in the box.

atozprintable.com

Name _____ Date _____

ADDITION TO 20

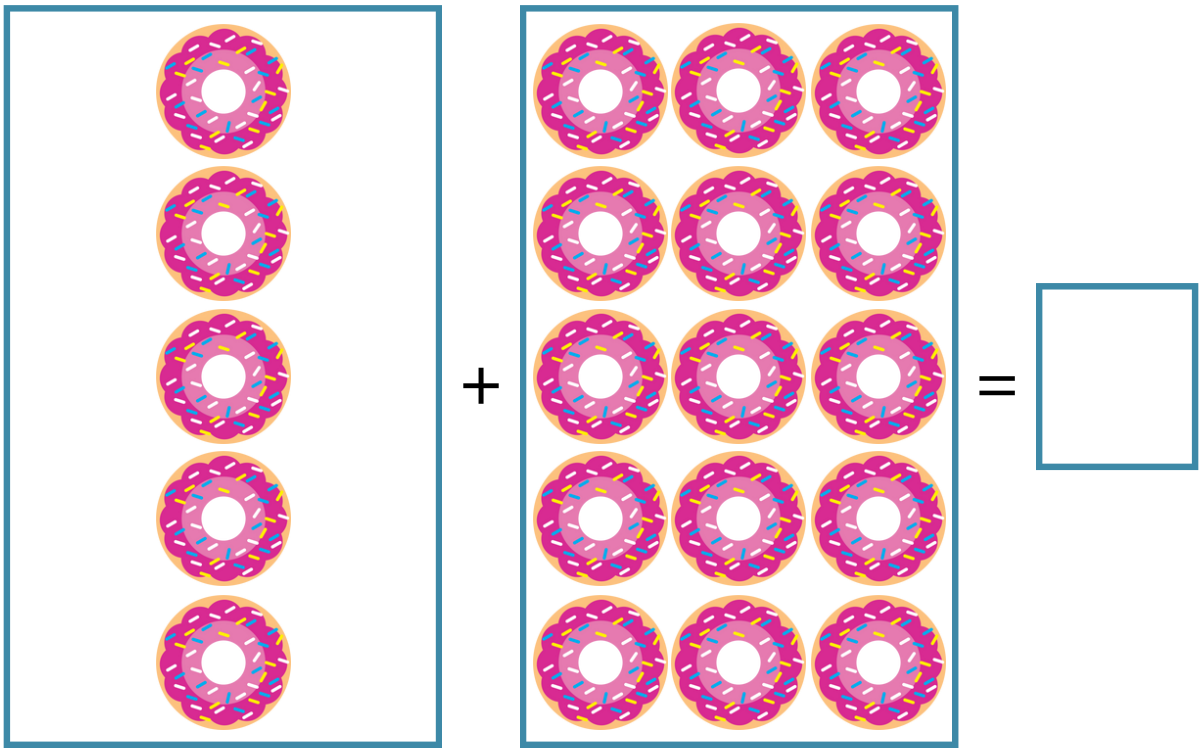

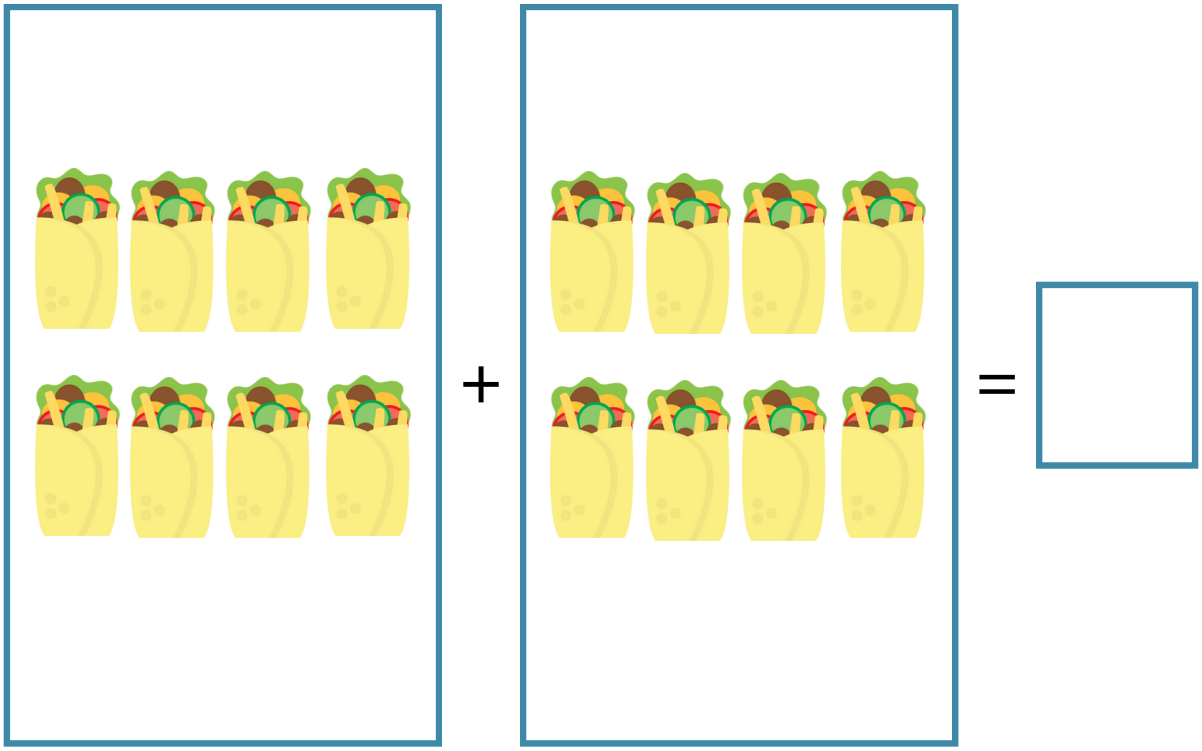

Count the pictures. Add and write the correct sum in the box.

atozprintable.com

Name _____ Date _____

ADDITION TO 20

Count the pictures. Add and write the correct sum in the box.

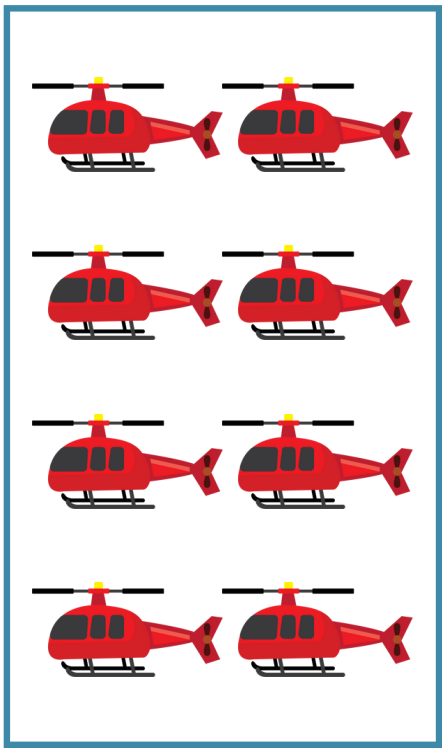

+

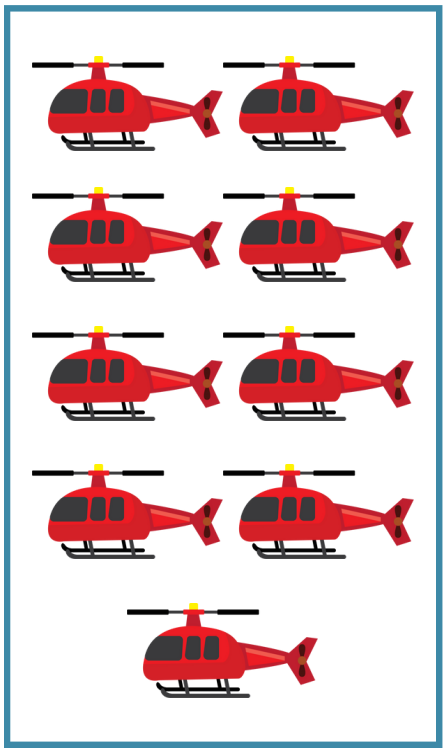

= ☐

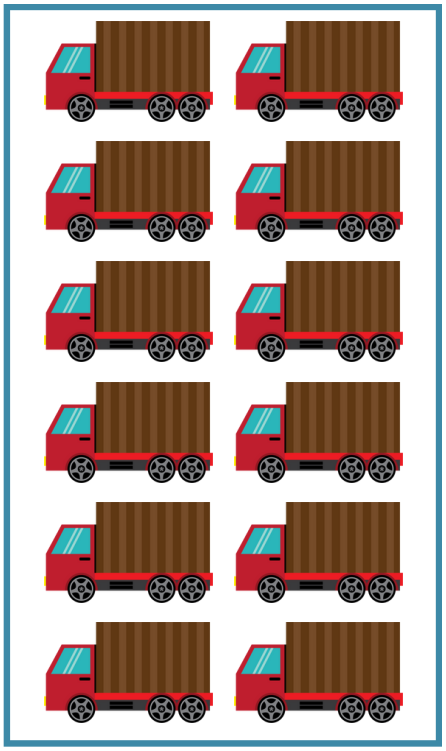

+

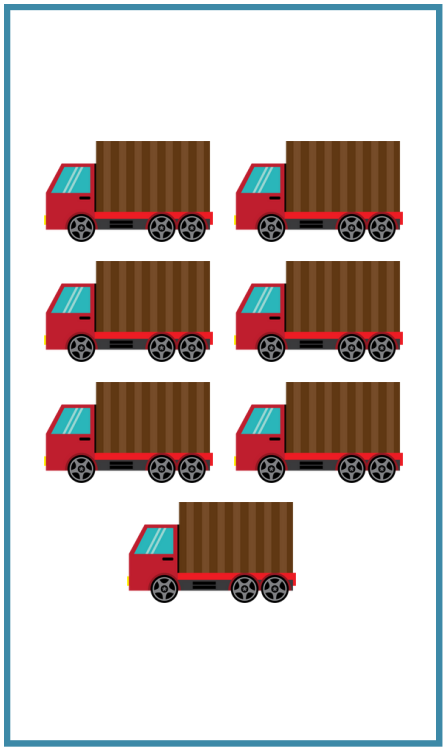

= ☐

atozprintable.com

Name _____ Date _____

ADDITION TO 20

Count the pictures. Add and write the correct sum in the box.

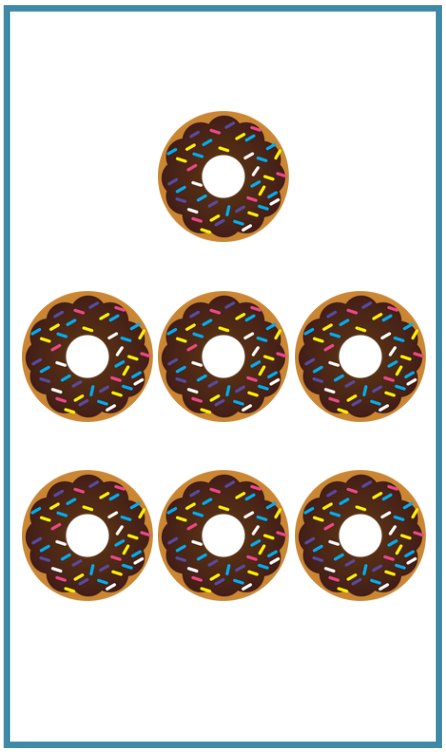

+

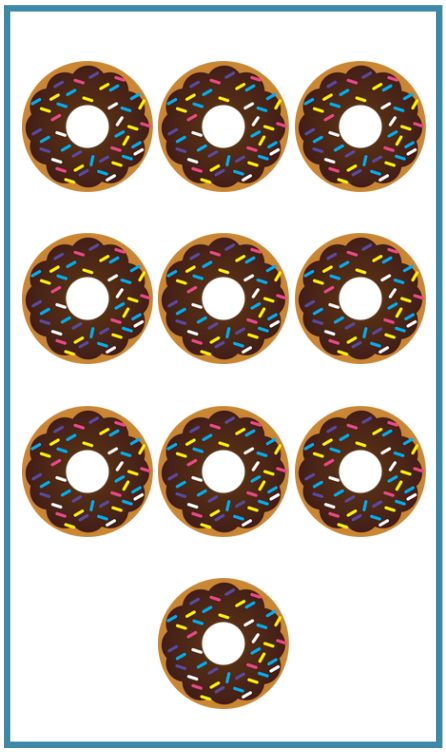

= ☐

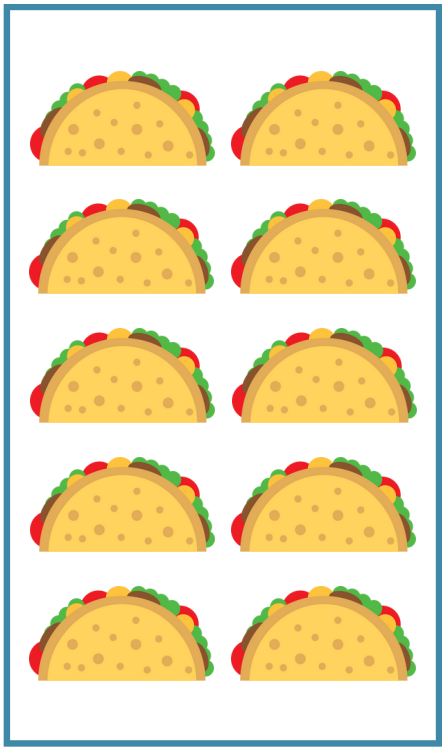

+

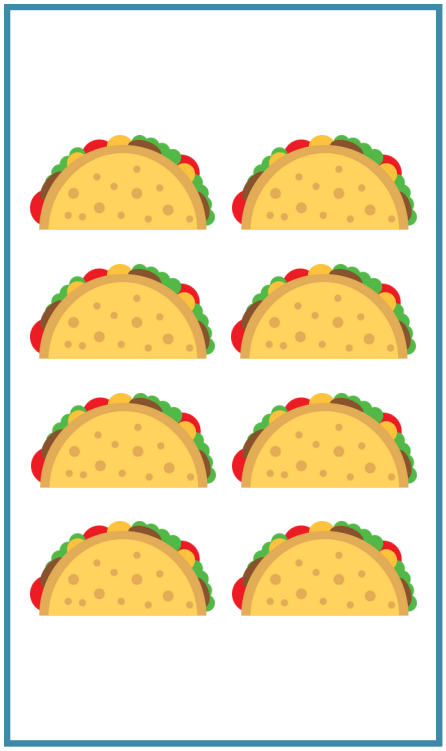

= ☐

atozprintable.com

Name _____ Date _____

ADDITION TO 20

Count the pictures. Add and write the correct sum in the box.

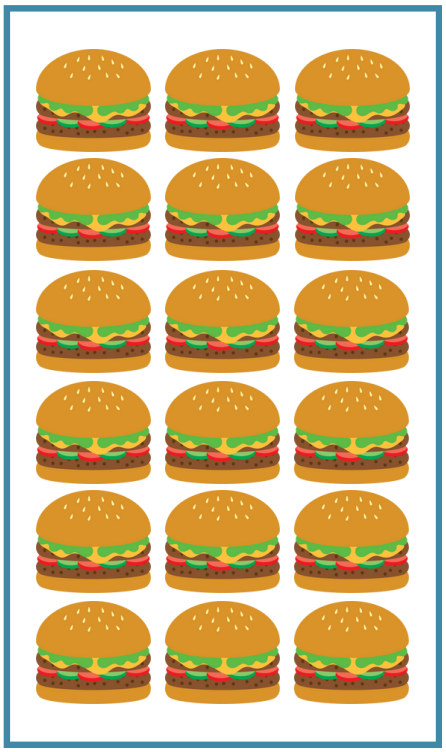

+

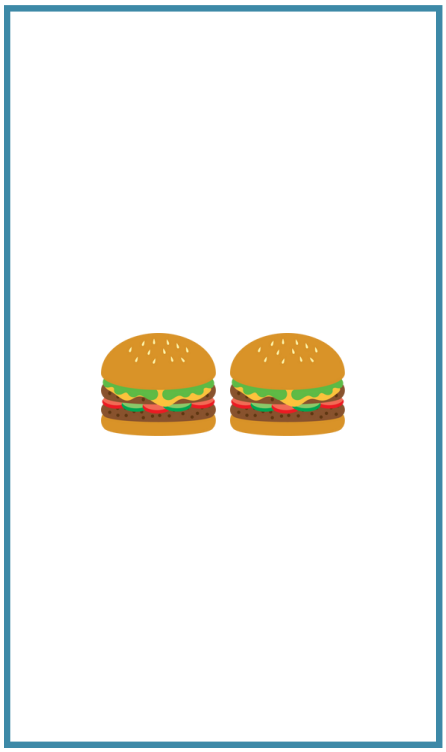

= ☐

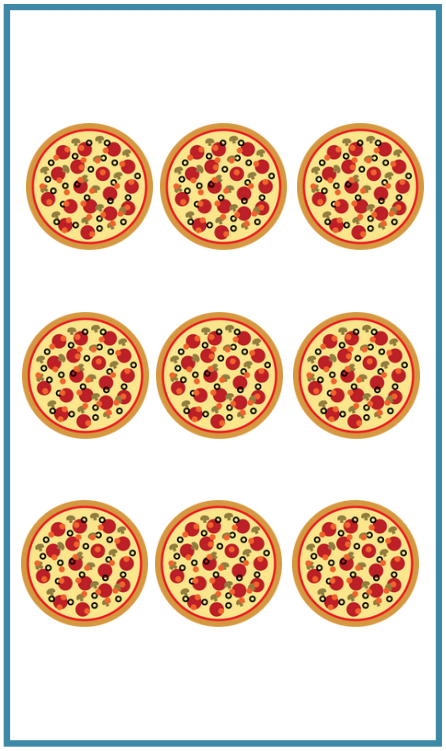

+

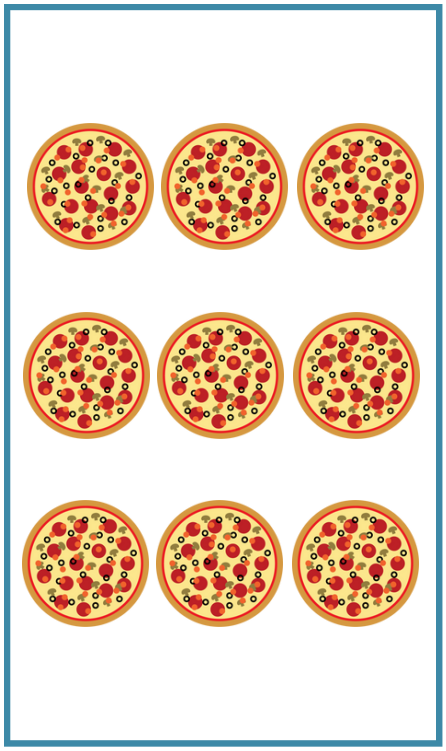

= ☐